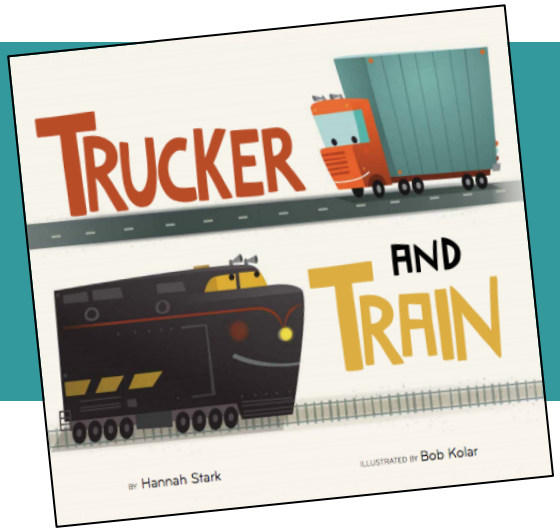

Math Activities

The following pages are intended to support early math skills after reading TRUCKER AND TRAIN.

Inside this downloadable you will find...

* Practice with patterns

* Practice counting by ones, twos, and tens

  Common Core Standards

  CCSS Math Content Standard K.CC.A.!

  CCSS Math Content Standard K.CC.A.3

  CCSS Math Content Standard K.CC.B.4.A

  CCSS Math Content Standard K.CC.B.4.A

  CCSS Math Content Standard K.CC.B.5

* Practice comparing amounts

  Common Core Standard

  CCSS Math Content Standard K.CC.C.6

Trucker and Train ©2019 Hannah Stark and Bob Kolar

Name _____

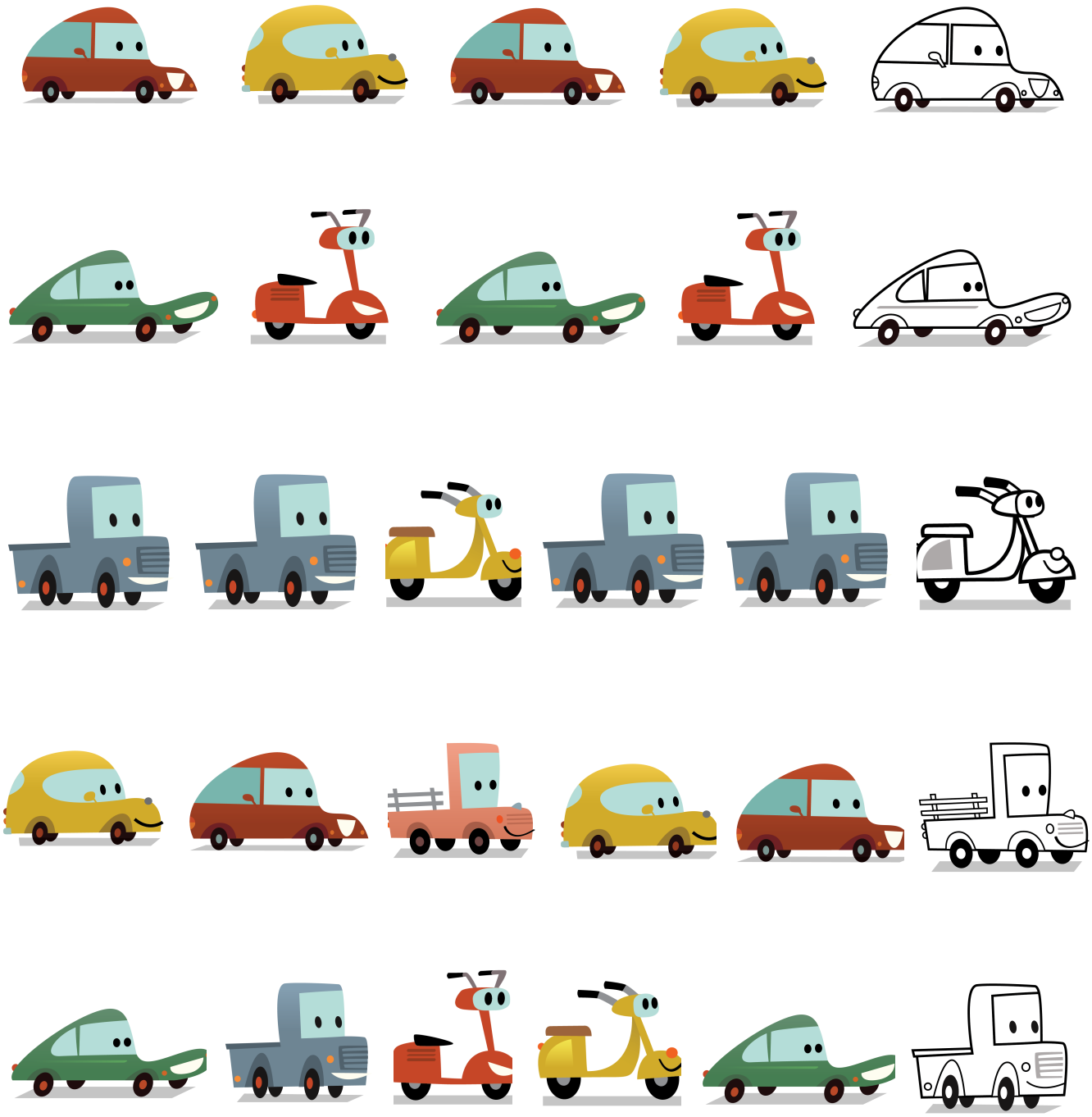

Continue each pattern. Color the last vehicle.

Trucker and Train ©2019 Hannah Stark and Bob Kolar

Name _____

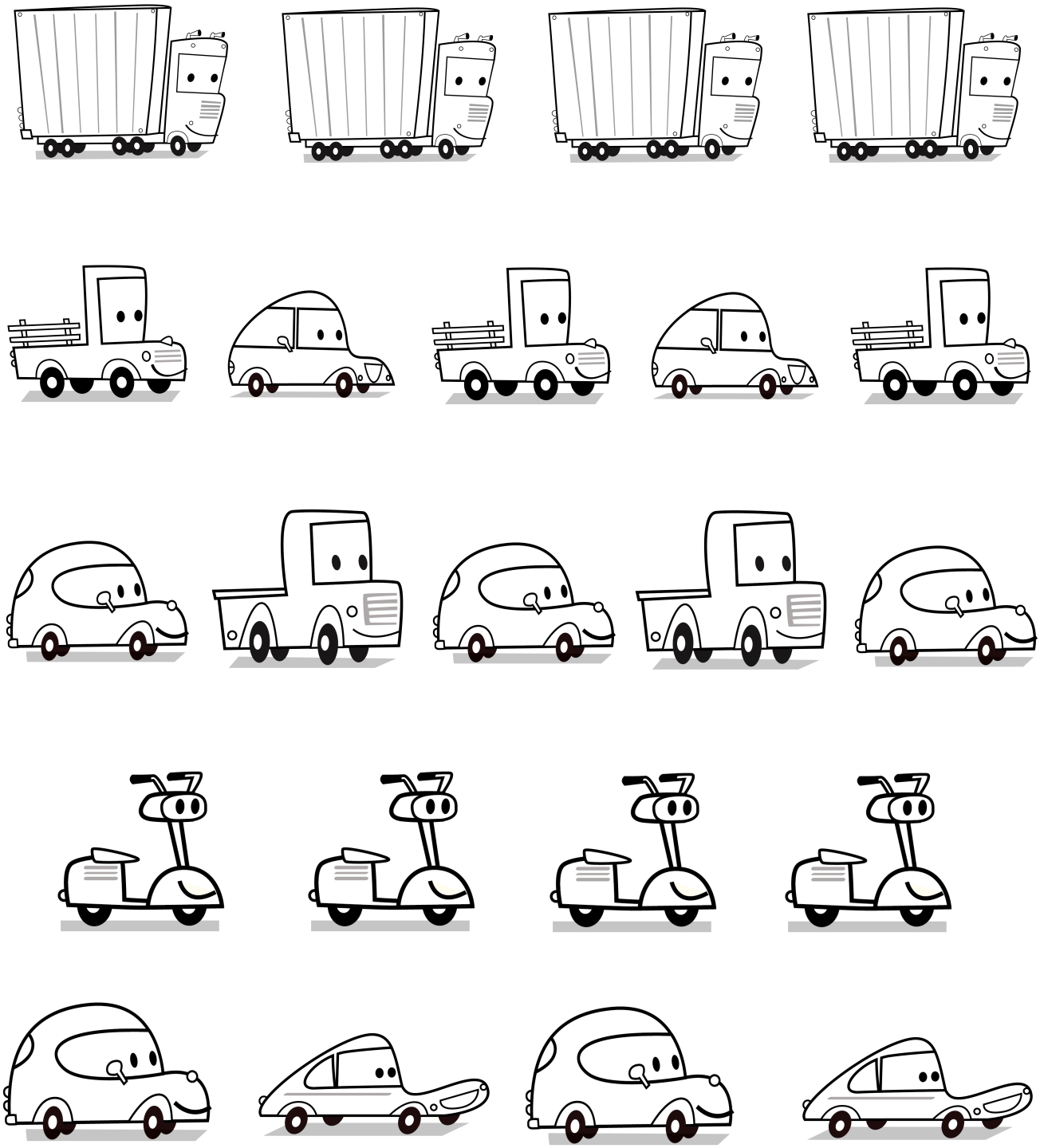

Color the vehicles in a pattern.

Trucker and Train ©2019 Hannah Stark and Bob Kolar

Name _____

How many vehicles are on each road?

Count and write.

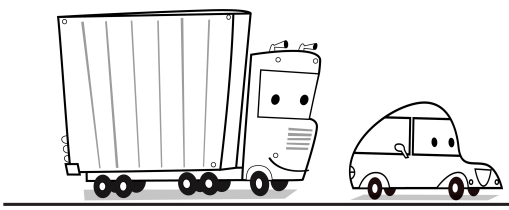

_____

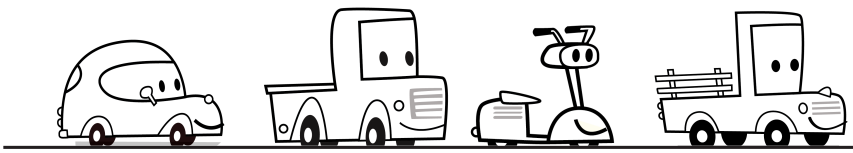

_____

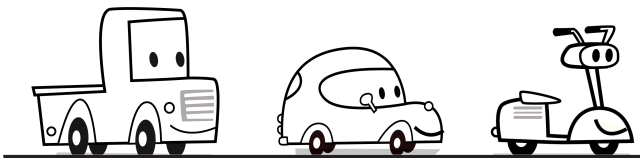

_____

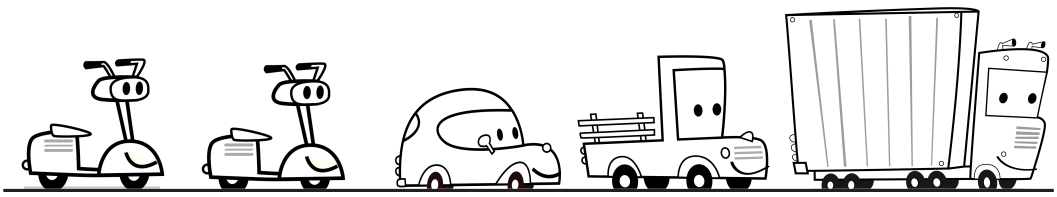

_____

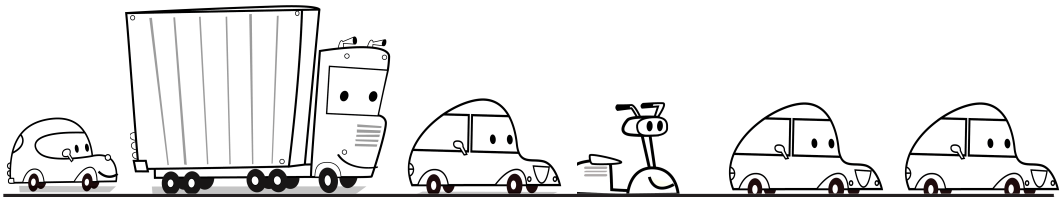

_____

Trucker and Train ©2019 Hannah Stark and Bob Kolar

Name _____

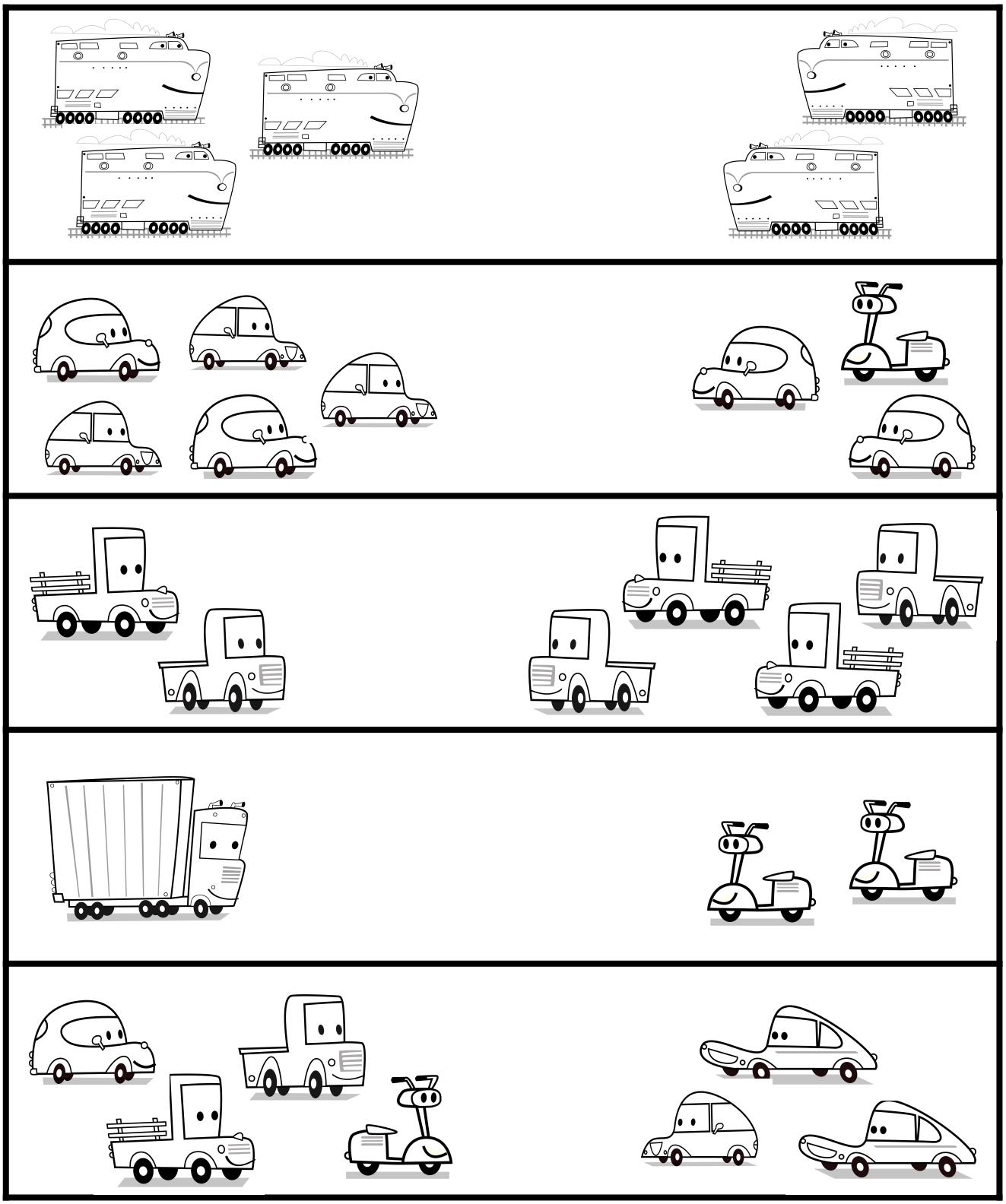

More or less? Circle each group of vehicles that has more.

Trucker and Train ©2019 Hannah Stark and Bob Kolar

Name _____

Trucker has ten tires. Count the tires by ten.

How many tires are there altogether?

10 _____ _____ _____

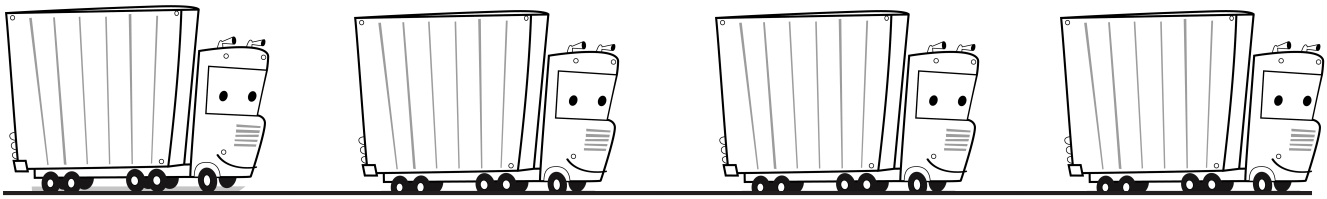

_____ _____ _____ _____

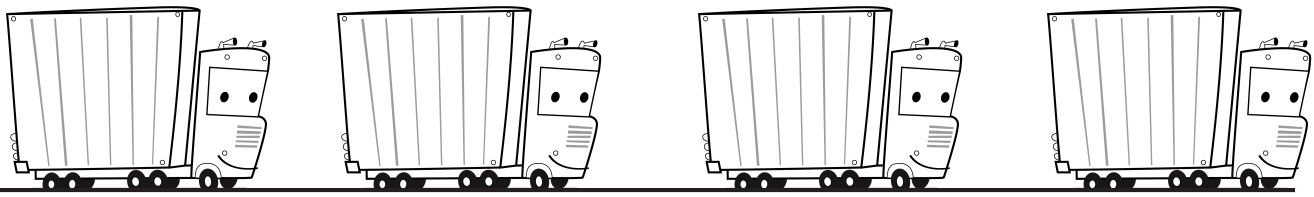

_____ _____ _____ _____

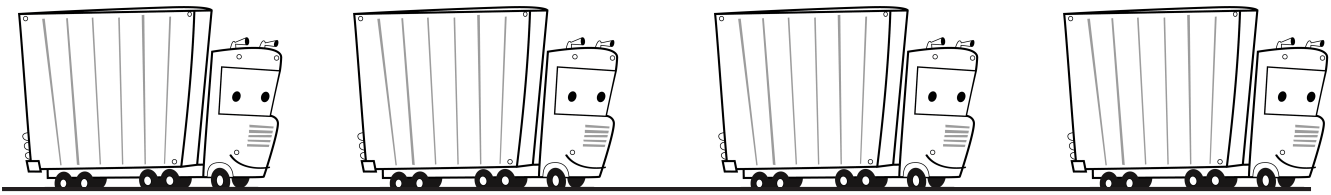

Trucker and Train ©2019 Hannah Stark and Bob Kolar

Name _____

Moped has two tires. Count the tires by two.

How many tires are there altogether?

2 _____ _____ _____ _____

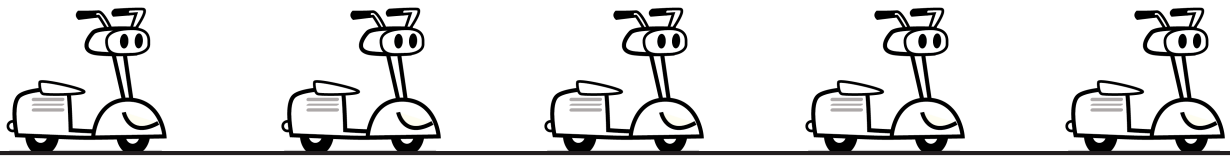

_____ _____ _____ _____ _____

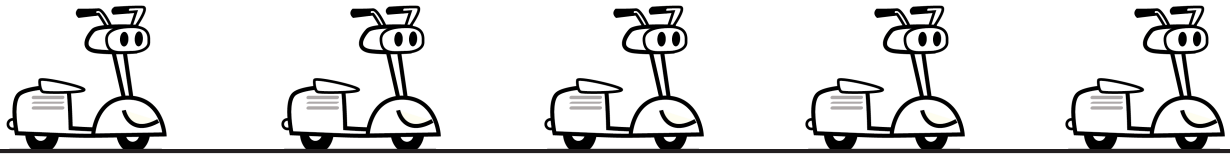

_____ _____ _____ _____ _____

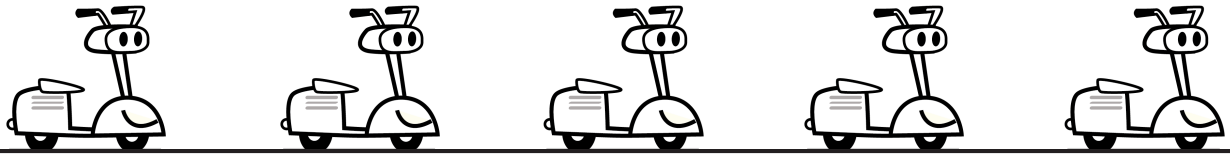

_____ _____ _____ _____ _____

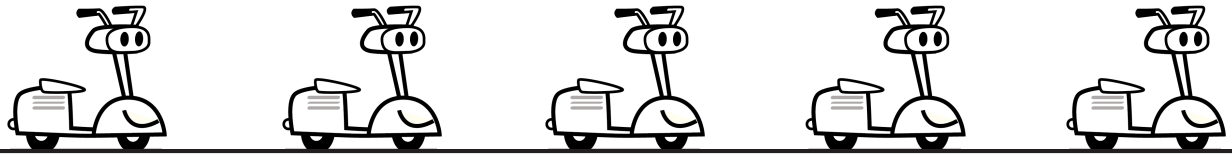

Trucker and Train ©2019 Hannah Stark and Bob Kolar